DIFFERENCE: Colour. Use **two** colours.

(a)

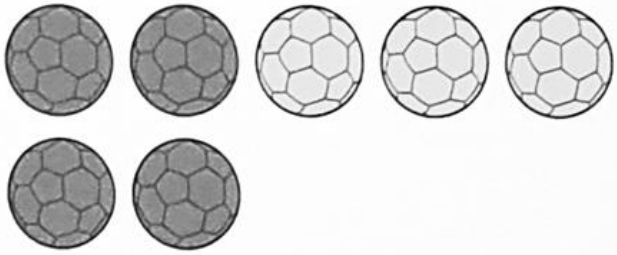

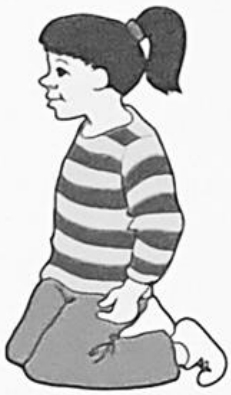

The difference is ☐.

(b)

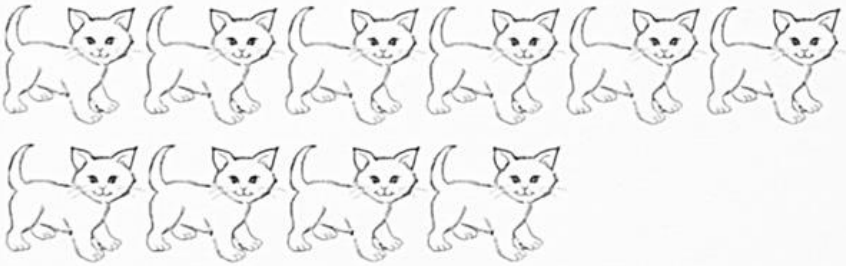

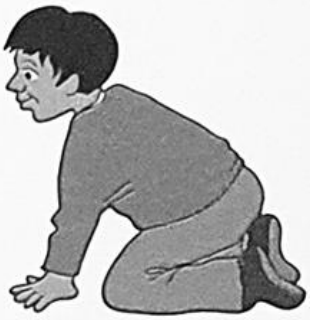

The difference is ☐.

(c)

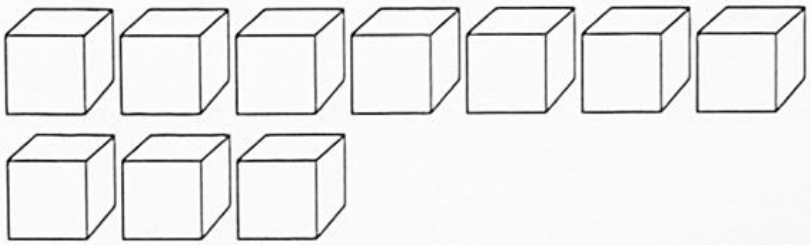

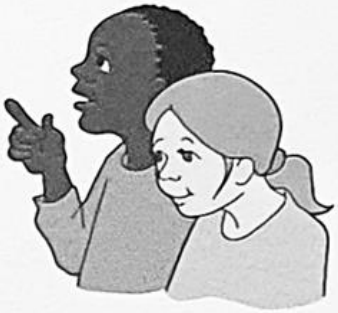

The difference is ☐.

(d)

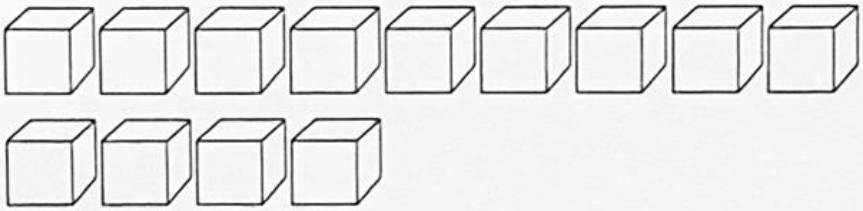

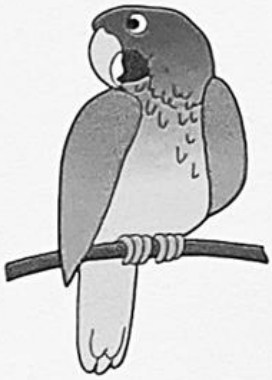

The difference is ☐.

(e)

What is the **difference** between 8 and 10? ☐

What is the **difference** between 2 and 9? ☐

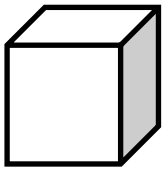

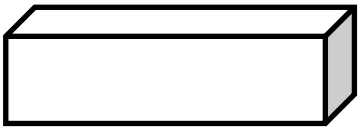

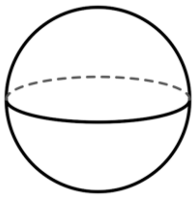

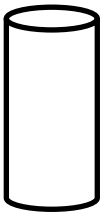

Name the 3D shapes below

cylinder	cube
cuboid	sphere

Draw the **hands**. Colour.

(g)

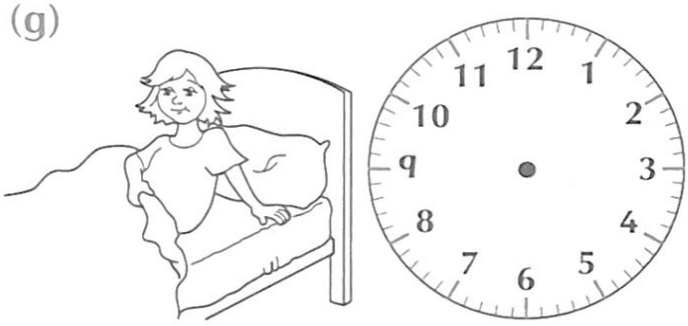

8 o'clock

(h)

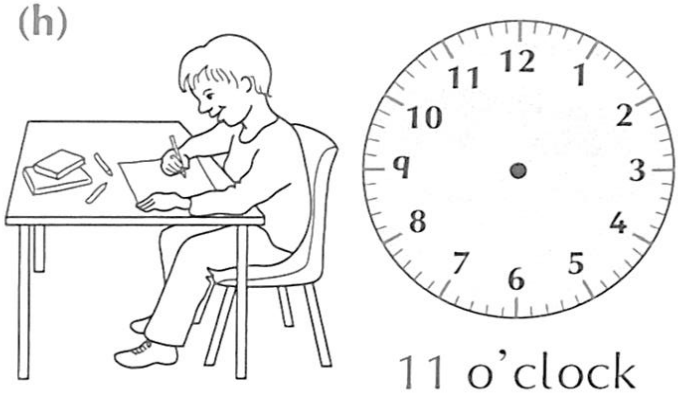

11 o'clock

(i)

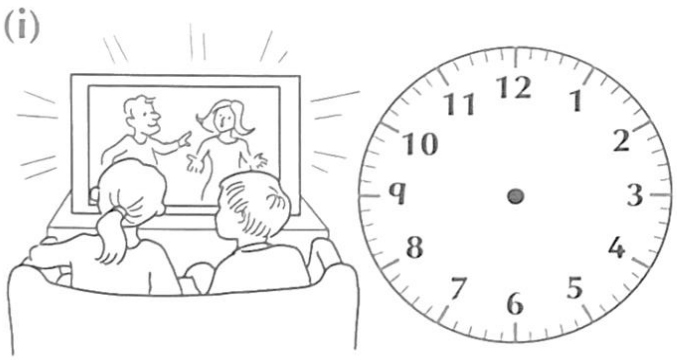

5 o'clock

(j)

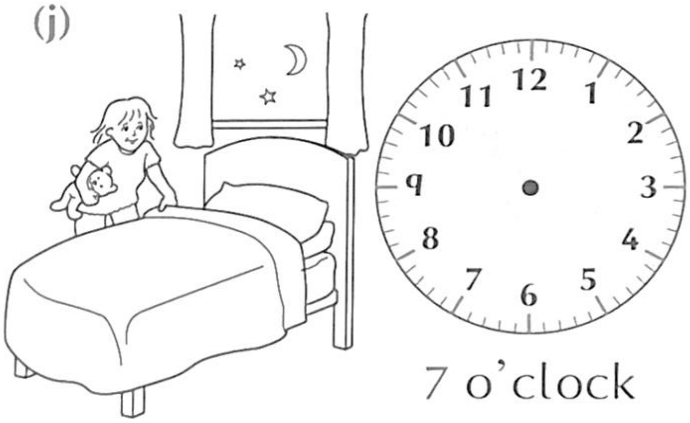

7 o'clock

What time is it?

(a)

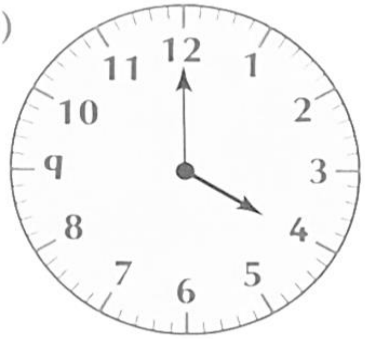

_____ o'clock

(b)

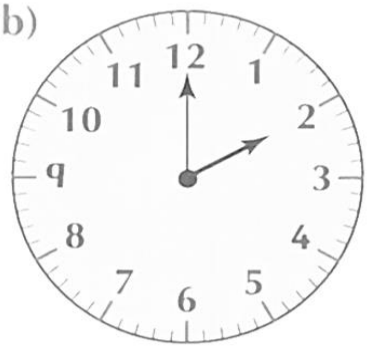

_____ o'clock

(c)

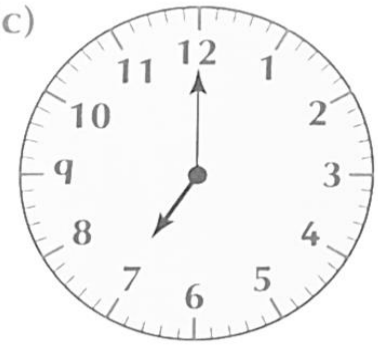

_____ o'clock

(d)

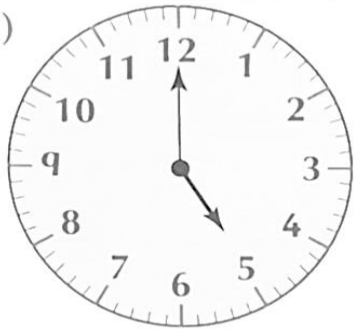

_____ o'clock

(e)

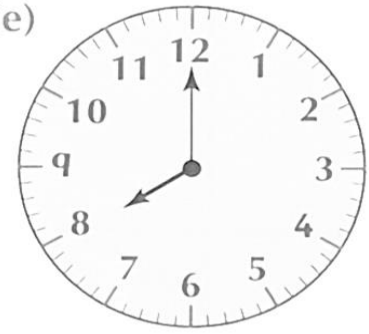

_____ o'clock

(f)

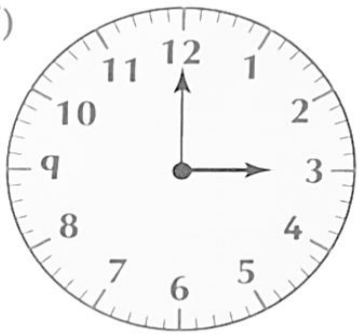

_____ o'clock

REVISION: Complete.

(a) 2 + 1 + 3 = _____ 1 + 4 + 3 = _____ 2 + 3 + 4 = _____

(b) 4 + 2 + 3 = _____ 3 + 5 + 2 = _____ 4 + 1 + 4 = _____

(c) 2 + 3 + 5 = _____ 5 + 1 + 3 = _____ 6 + 3 + 1 = _____

(d) 4 + 3 + 2 = _____ 2 + 1 + 5 = _____ 3 + 7 + 0 = _____

(e)

2	3	4	2	1	5	3
4	3	4	5	4	1	4
+ 1	+ 3	+ 2	+ 2	+ 5	+ 2	+ 1
_____	_____	_____	_____	_____	_____	_____
_____	_____	_____	_____	_____	_____	_____

John has 4 marbles. Jane has 6 marbles. How many marbles have they in total?

I have 5 sweets. Mum gives me 2 more. How many have I altogether?